**Use the map in your Kansas packet to mark each of these regions.**
**Be sure to show the color or symbol you used in the legend!**

**Legend**

High Plains

Smoky Hills

Flint Hills

Red Hills

Prairie

Draw 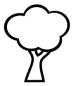 in the part of Kansas that your packet says did have trees when white settlers arrived in 1854.

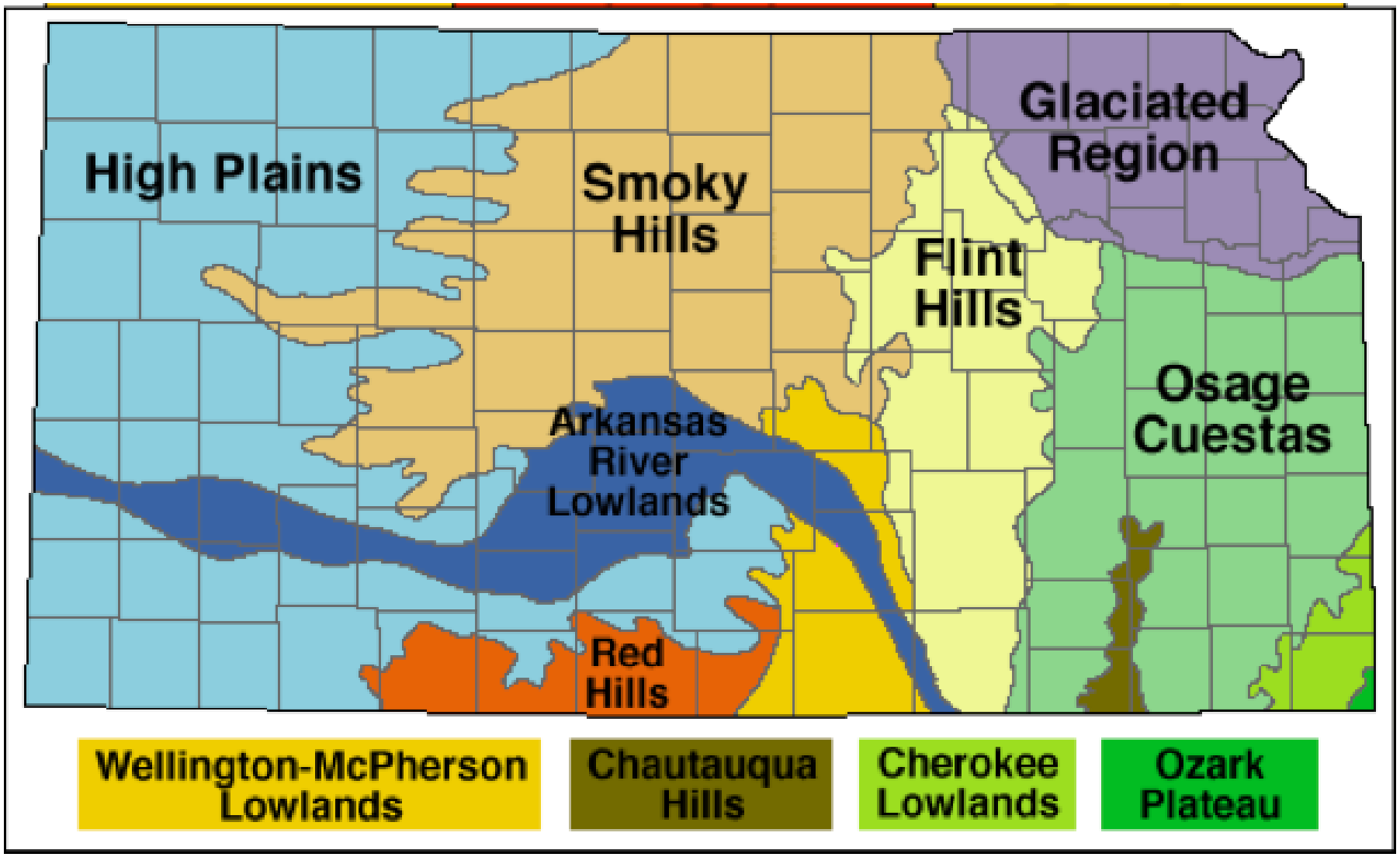


Which side of the state contains the High Plains? _____

What caused the lowlands region that goes mostly east/west? _____

What kind of landforms would you see in the central regions of Kansas? _____

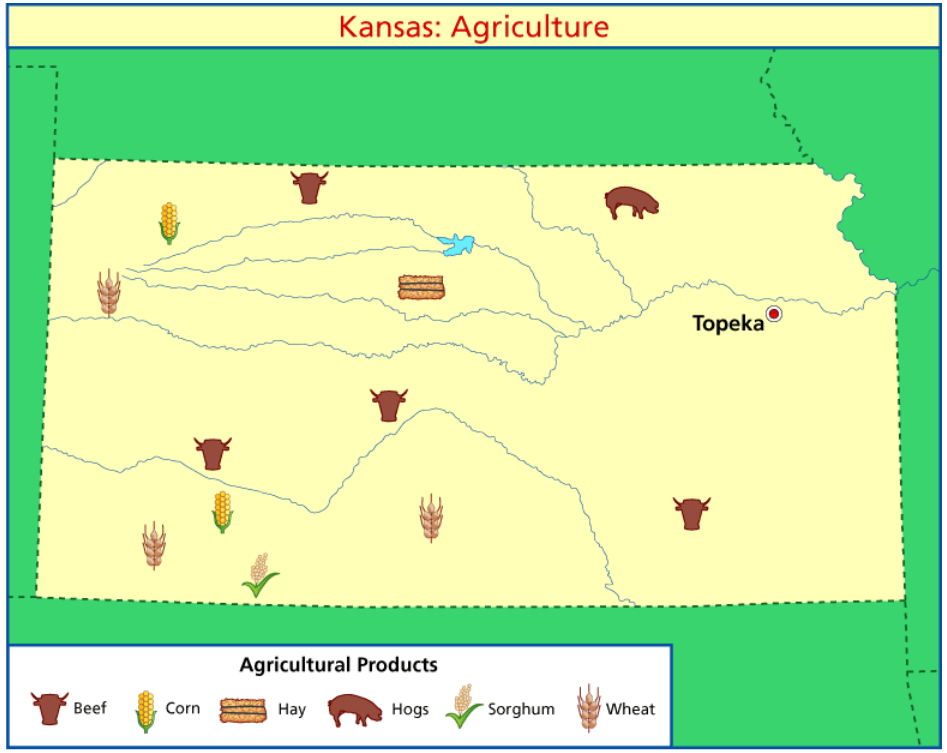


© Infobase Learning

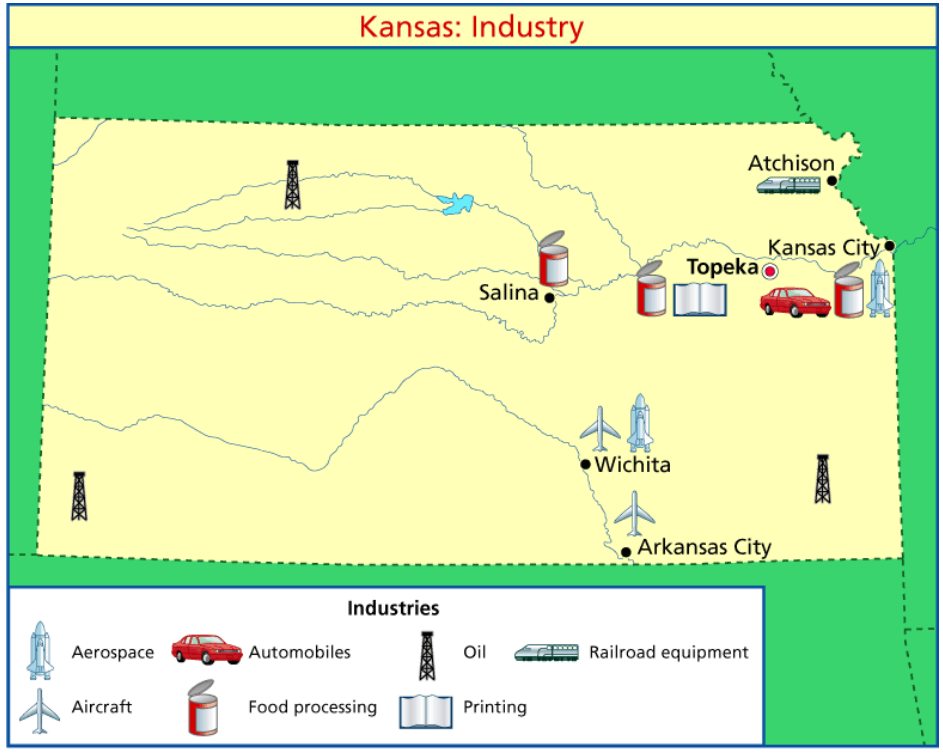


© Infobase Learning

**Consider these maps of Kansas Agriculture and Kansas Industry.**

Are there more agricultural products in the western part of Kansas or eastern part? _____

Name two agricultural products that come from Kansas. _____

_____

Are there more industrial products in the western part of Kansas or eastern part? _____

Name two industrial products that come from Kansas. _____

_____